4 Multiplication

Q1. Tick the correct multiplication fact for:

3 + 3 + 3 + 3 + 3

a. 3 × 5 = 15

b. 5 × 3 = 15

Q2. Match the statement in Group A to its answers in Group B:

Group A	Group B
a. Any number multiplied by 1 is	a number ending with the digit 0.
b. Any number multiplied by zero is always	the number itself.
c. The product of any number multiplied by 5 will always be	zero.
d. The product of any number multiplied by 10 will always be	a number ending with the digit 0 or 5.

Q3. Apply multiplication facts to fill in the blanks:

a. ____ × 23 = 23

b. _____ × 5 = 0

c. 13 × __ = 13

d. 4 × 10 = ____ × 4 = __

Q4. Without multiplying the following compare and put the correct sign <, > or =.

a. 2 × 5 ☐ 2 × 7

b. 1 × 18 ☐ 18 × 1

c. 9 × 4 ☐ 9 × 2

d. 5 × 6 ☐ 5 × 8

Copyright © 2017 Macmillan Publishers India Private Limited. All rights reserved.

Q5. Without multiplying tick the notepad that shows the correct product.

a. 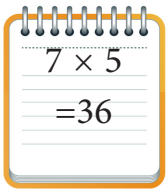

b. 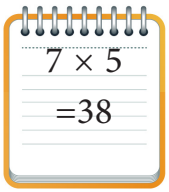

c. 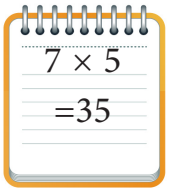

Q6.

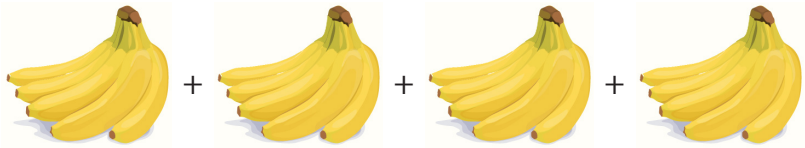

Write the correct multiplication fact for the following picture:

= _____ × _____ = _____

Q7.

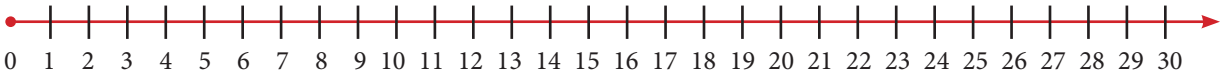

Multiply on the number line.

3 × 6 = ___ times ___

= ____

Q8. Arrange the numbers vertically and multiply.

a. 4 × 9

	T	O
×		

b. 3 × 6

	T	O
×		

Q9.

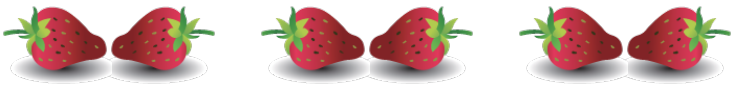

Swati ate 2 strawberries 3 times a day. How many strawberries did Swati eat in the whole day?

Answer: Swati ate ___ × ___ strawberries = ____ strawberries

Q10.

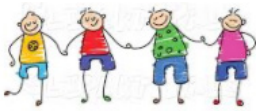

7 groups of people, with 4 people in each

group is equal to ____ × ____ = _____ people

Copyright © 2017 Macmillan Publishers India Private Limited. All rights reserved.

Q11. Complete the table given below:

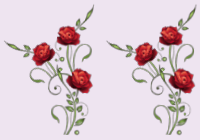	3 + 3 = ___ × ___	___ roses
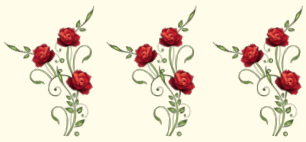	3 + 3 + 3 = ___ × ___	___ roses
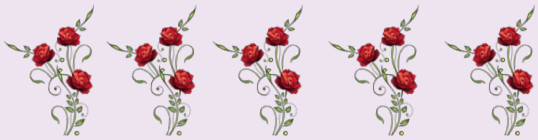	3 + 3 + 3 + 3 + 3= ___ × ___	___ roses
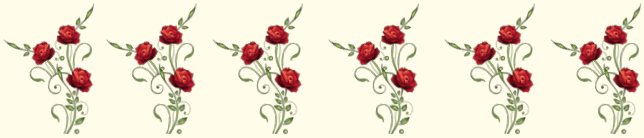	3 + 3+ 3 + 3 + 3 + 3 = ___ × ___	___ roses

Q12. Match the expressions having the same product:

Group A	Group B
5 × 8	8 × 1
2 × 4	2 × 8
2 × 9	10 × 4
4 × 4	3 × 6

Q13. Draw squares in the boxes to illustrate the following multiplication fact. Fill in the blanks with correct numbers.

2 × 3 = 6

☐ + ☐ = _____ + _____ = _____ × _____ = _____

Copyright © 2017 Macmillan Publishers India Private Limited. All rights reserved.

Q14. Match the pictures to the multiplication facts they represent.

Picture	Multiplication Fact
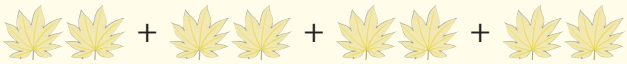	$3 \times 5 = 15$
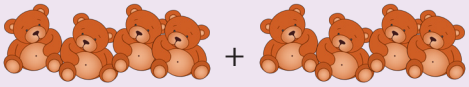	$4 \times 2 = 8$
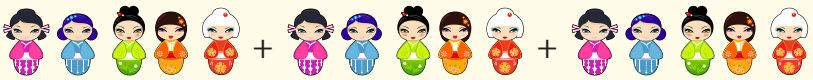	$5 \times 3 = 15$
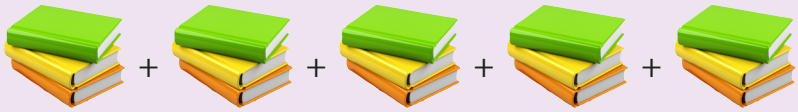	$2 \times 4 = 8$

Q15. Tick all the correct statements:

a. 2 times 3 = 3 times 2

b. $4 \times 5 = 2 \times 10$

c. $3 \times 5 = 15 \times 0$

d. 7 times 2 = 2 times 7 = 14

Copyright © 2017 Macmillan Publishers India Private Limited. All rights reserved.

ANSWERS

1. (b)

2.

Group A	Group B
a. Any number multiplied by 1 is	the number itself.
b. Any number multiplied by zero is always	zero.
c. The product of any number multiplied by 5 will always be	a number ending with the digit 0 or 5.
d. The product of any number multiplied by 10 will always be	a number ending with the digit 0.

3. a. 1 b. 0 c. 1 d. 10, 40

4. a. < b. = c. > d. <

5. (c)

6. $4 \times 5 = 20$

7.

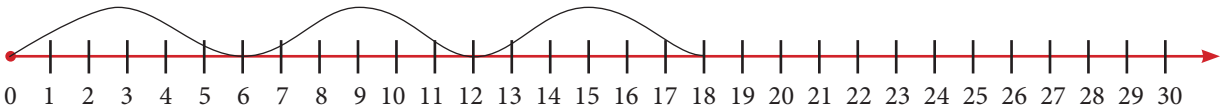

3 times 6 = 18

8. a.

	T	O
		4
×		9
	3	6

b.

	T	O
		3
×		6
	1	8

9. 2, 3, 6

10. 7, 4, 28

11.

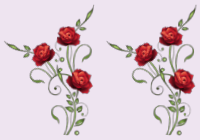	$3 + 3 = 2 \times 3$	6 roses
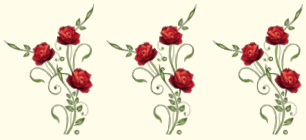	$3 + 3 + 3 = 3 \times 3$	9 roses

Copyright © 2017 Macmillan Publishers India Private Limited. All rights reserved.

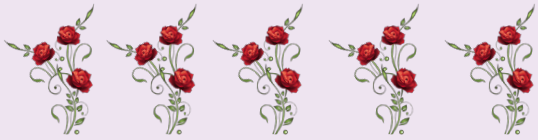	$3 + 3 + 3 + 3 + 3 = 5 \times 3$	15 roses
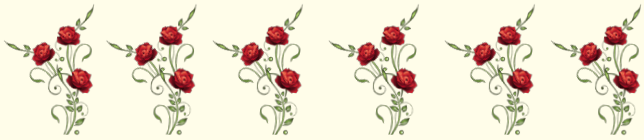	$3 + 3 + 3 + 3 + 3 + 3 = 6 \times 3$	18 roses

12.

Group A	Group B
5×8	10×4
2×4	8×1
2×9	3×6
4×4	2×8

13. 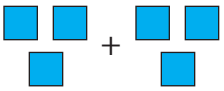 $= 3 \times 3 = 2 \times 3 = 6$

14.

Picture	Multiplication Fact
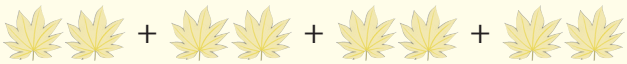	$4 \times 2 = 8$
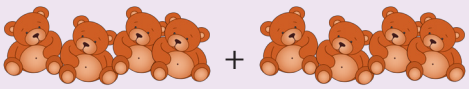	$2 \times 4 = 8$
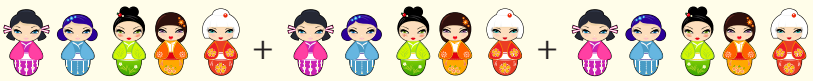	$3 \times 5 = 15$
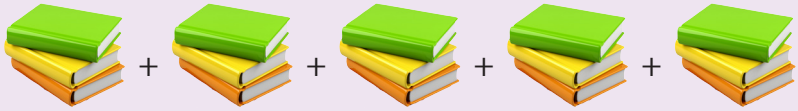	$5 \times 3 = 15$

15. (a), (b), (d)

Copyright © 2017 Macmillan Publishers India Private Limited. All rights reserved.